Nume și prenume:	Data:

1.*

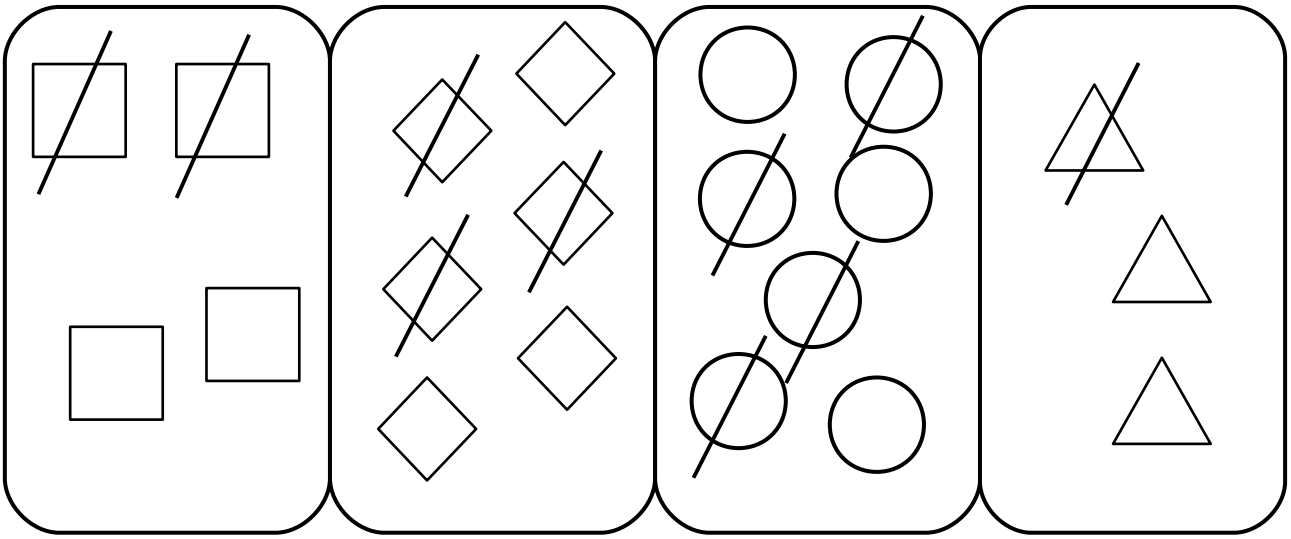

Scrie operațiile de scădere după model.*

4 – 2 = 2 _____ _____ _____

2.Colorează atâtea figuri geometrice câte se cer!

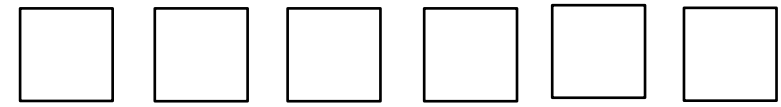	4
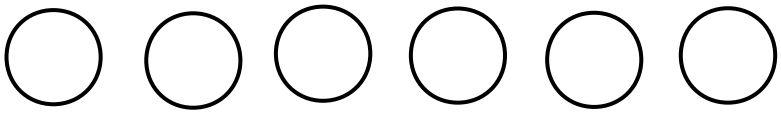	5
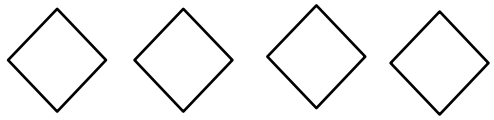	2
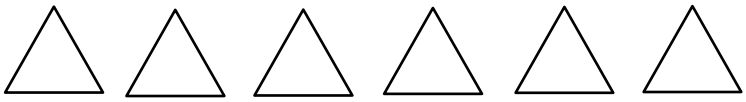	6